МЕЖРЕГИОНАЛЬНАЯ МОНТЕССОРИ АССОЦИАЦИЯ

Смирнова Н.Н.

тетрадь для самостоятельной работы по математике

Часть 1.

Для дошкольных
Монтессори – групп

Снежинск

2004 г.

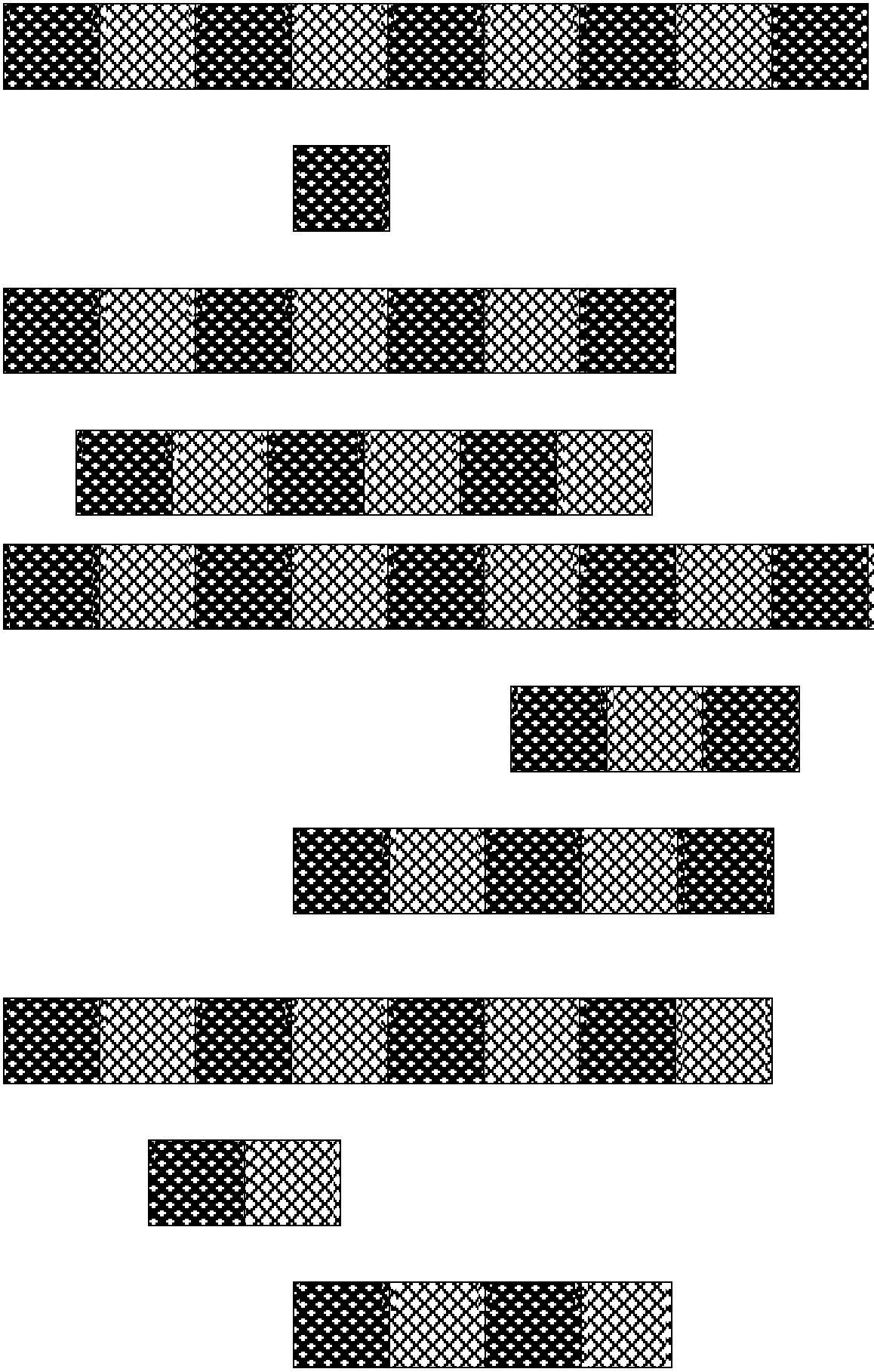

Соедини штангу с подходящей табличкой.

1

2

3

4

5

6

7

8

9

10

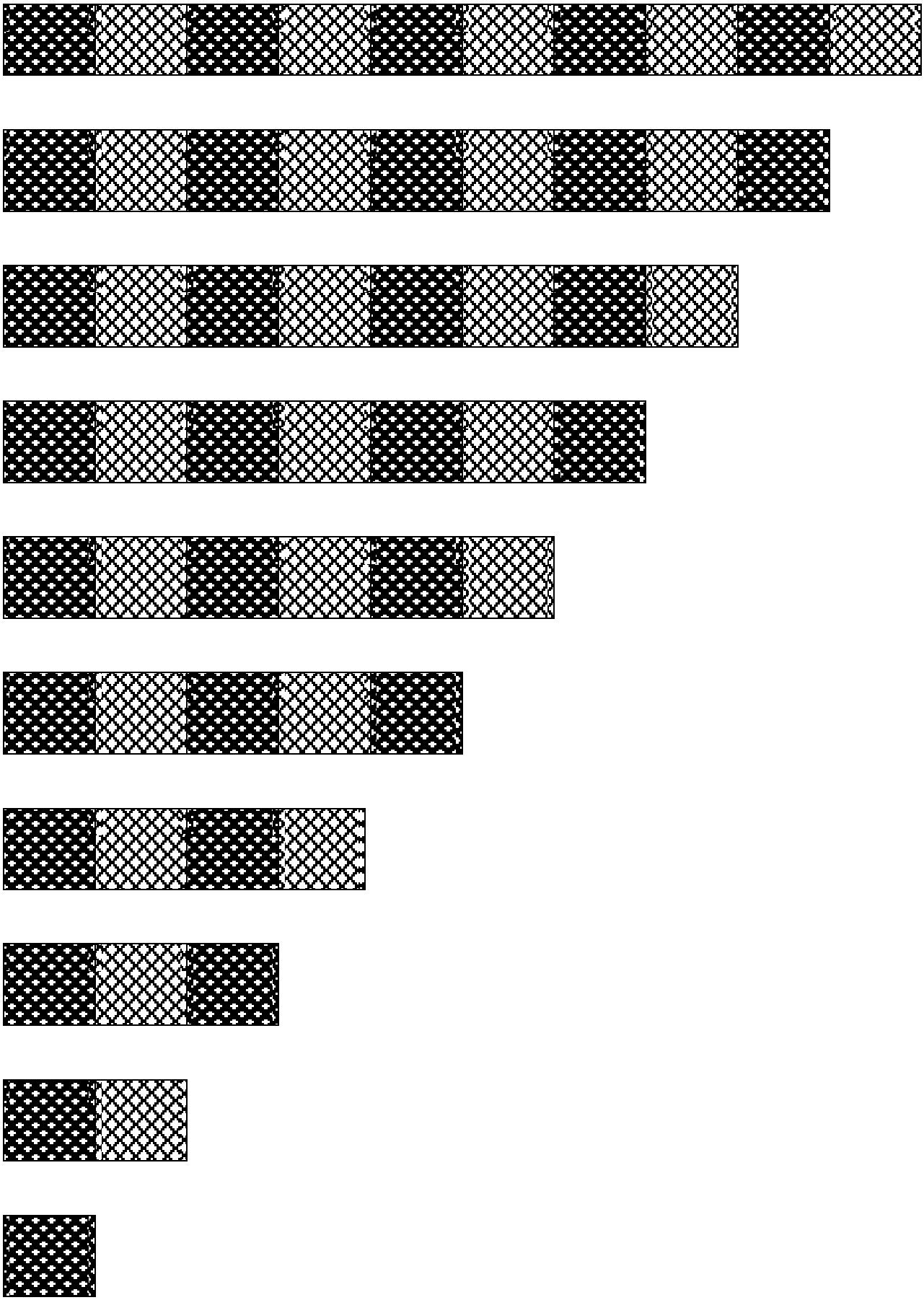

Соедини штангу с подходящей табличкой.

4

3

9

7

2

6

10

5

8

1

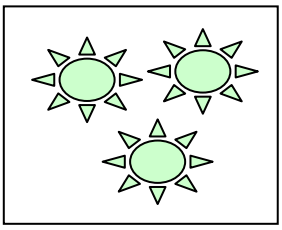

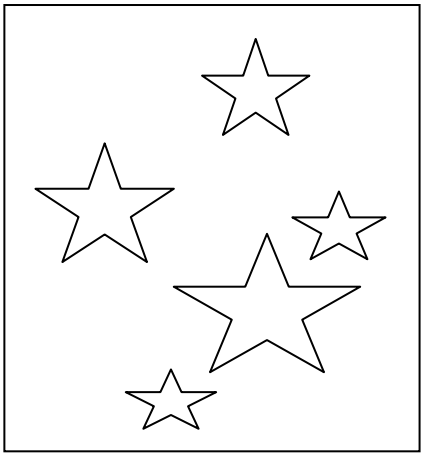

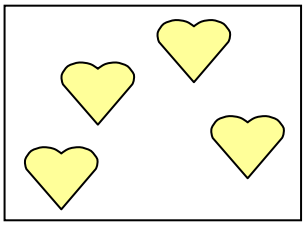

Посчитай количество предметов на каждом рисунке и соедини с подходящим числом.

6

3

2

5

4

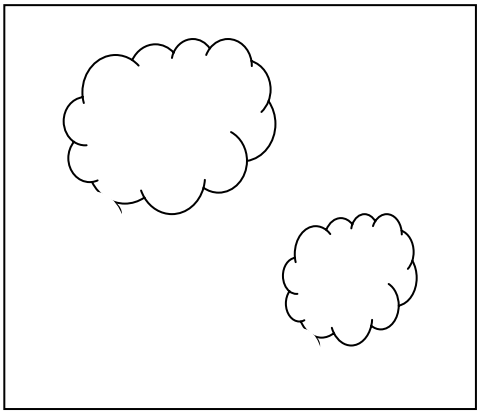

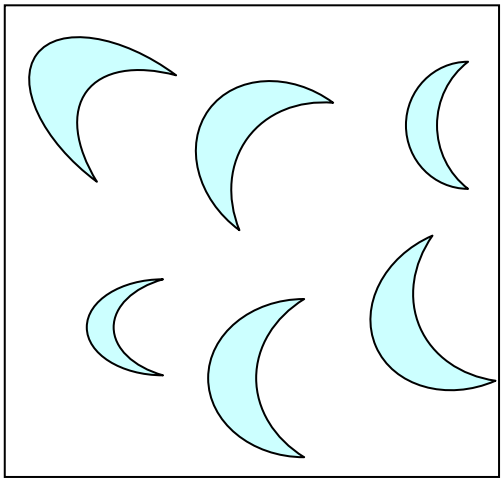

Раскрась рисунок. Количество крестиков и цифры внизу подскажут тебе, какой выбирать цвет.

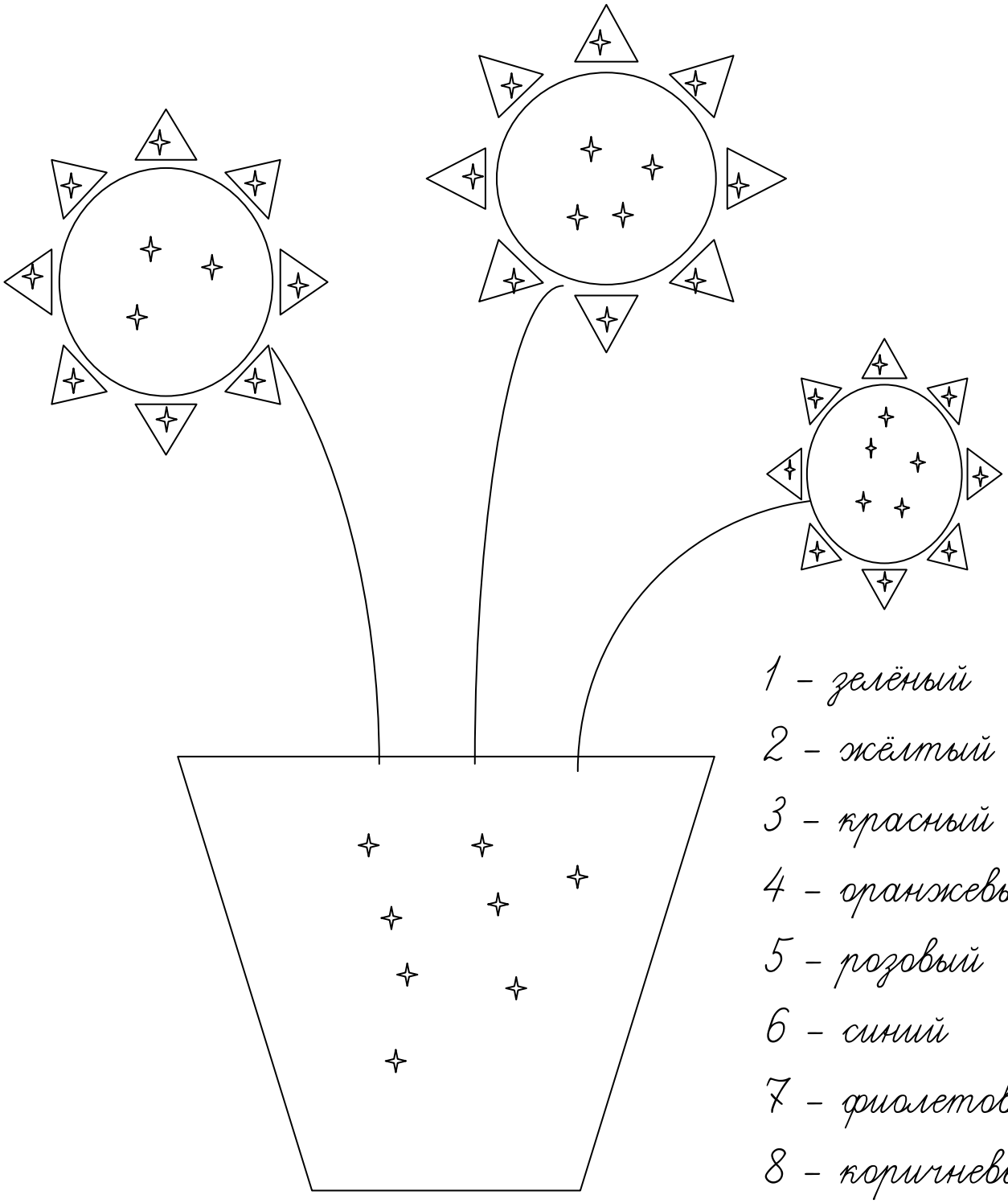

1 – зелёный

2 – жёлтый

3 – красный

4 – оранжевый

5 – розовый

6 – синий

7 – фиолетовый

8 – коричневый

9 – серый

Составь длинную штангу из коротких разными способами и раскрась. Подпиши все штанги.

Образец:

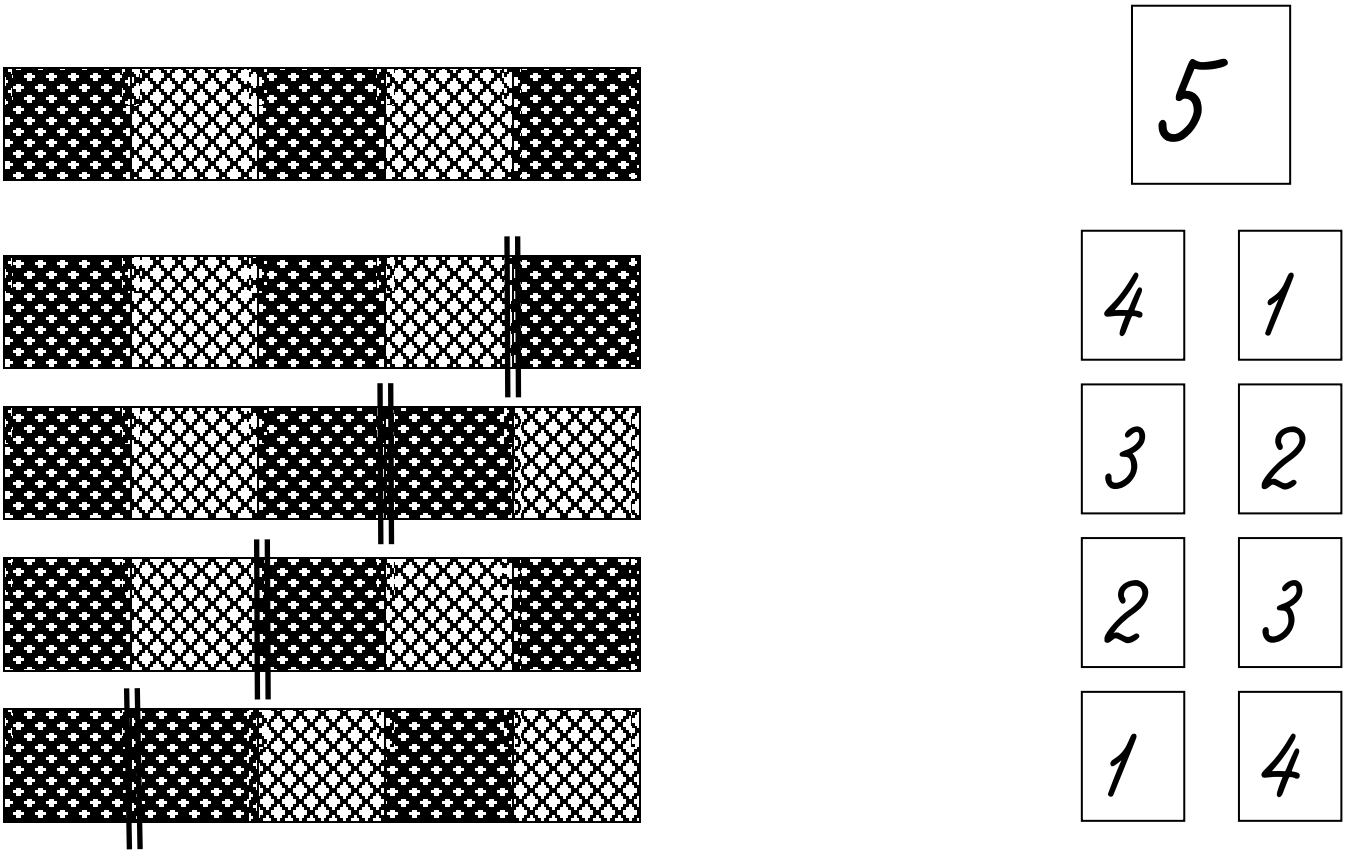

Задания

№1

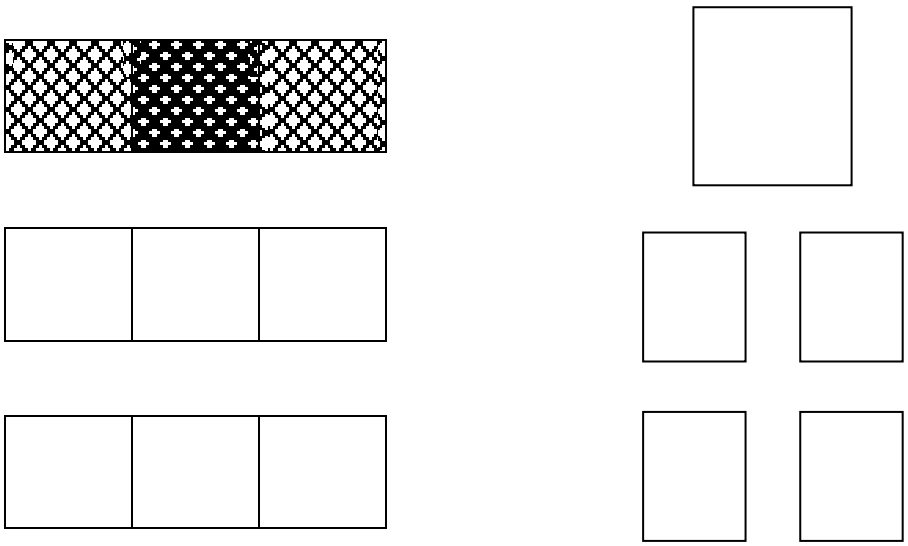

№2

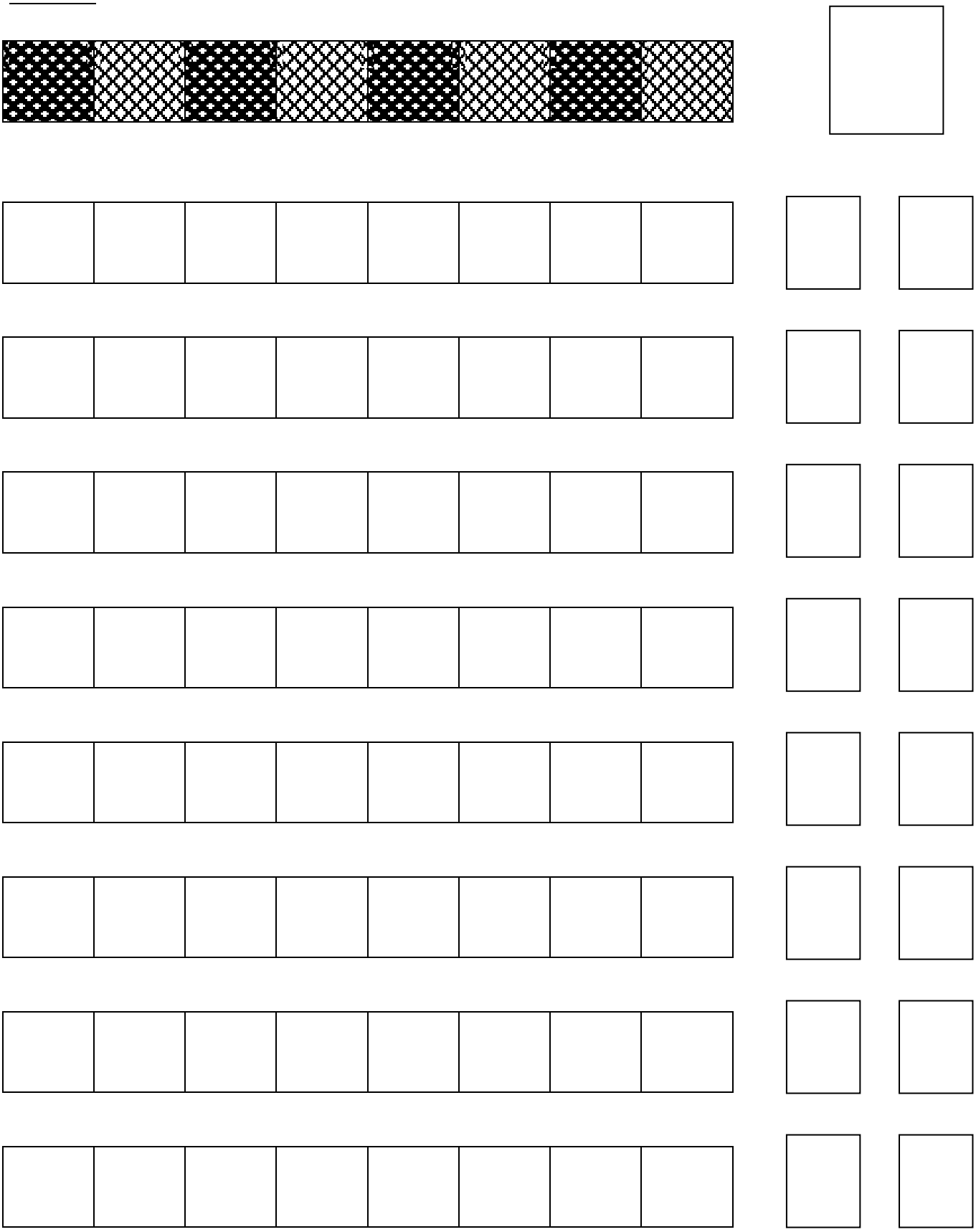

№3

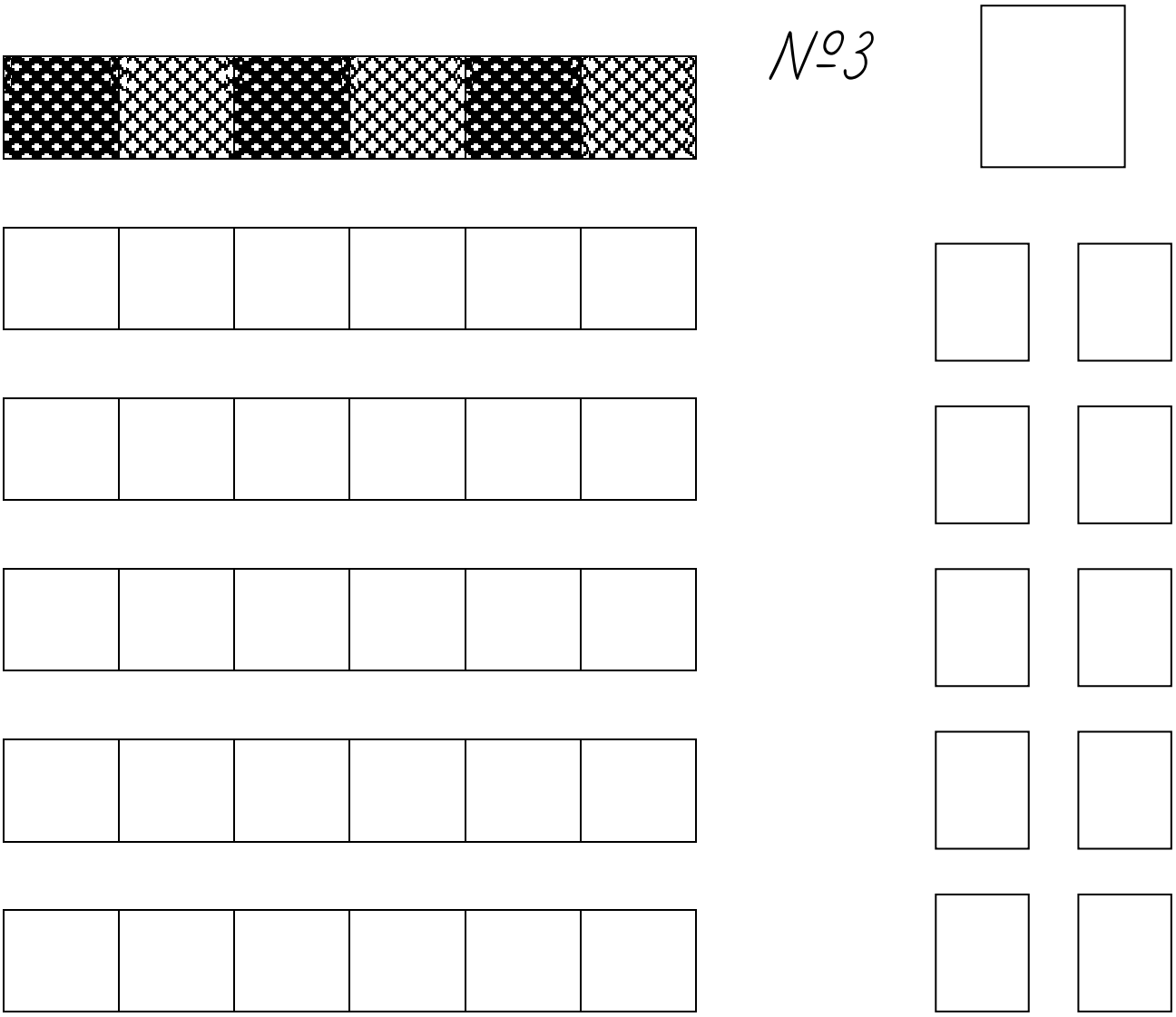

№4

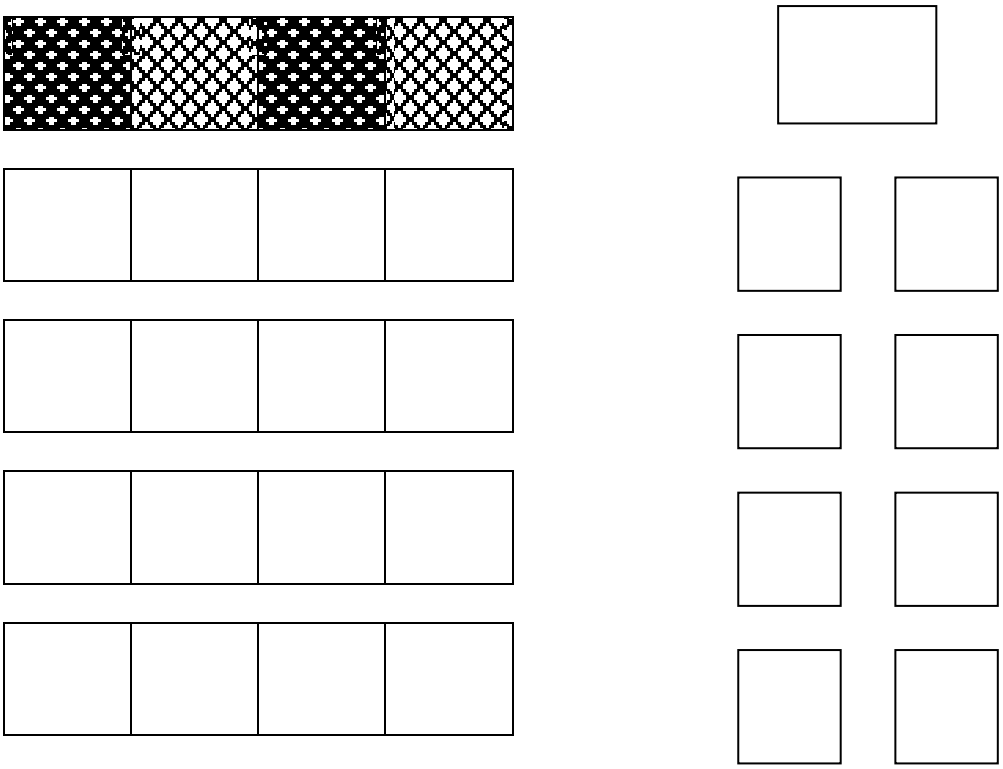

№5

Сравни две штанги. Какая длиннее? Раскрась её. Отметь, насколько она длиннее. Подпиши всё.

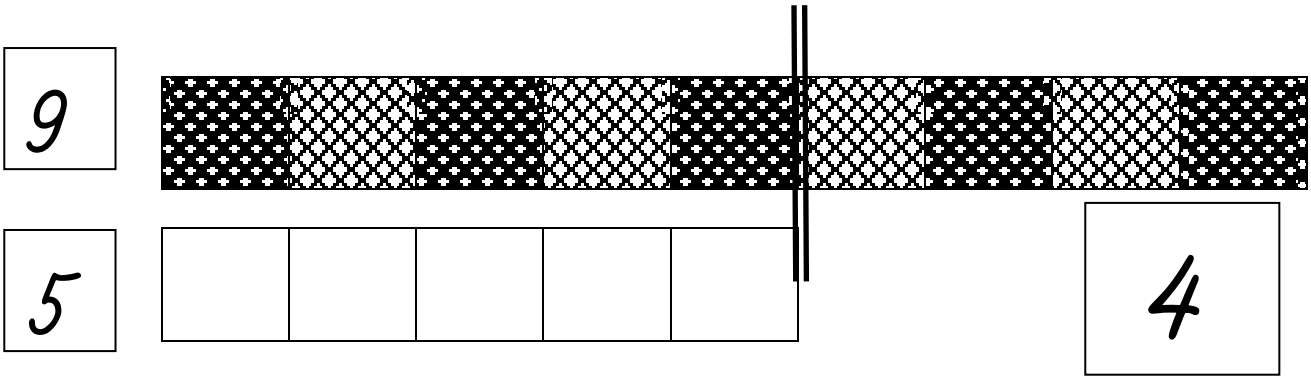

Образец:

Задание:

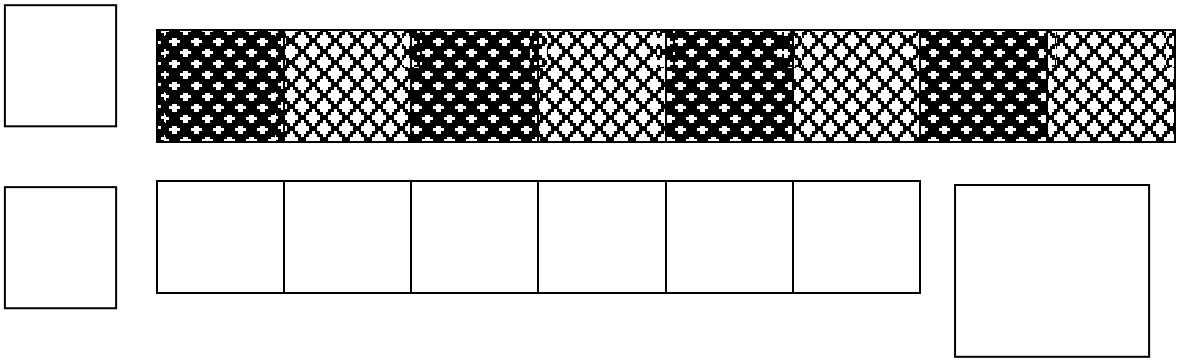

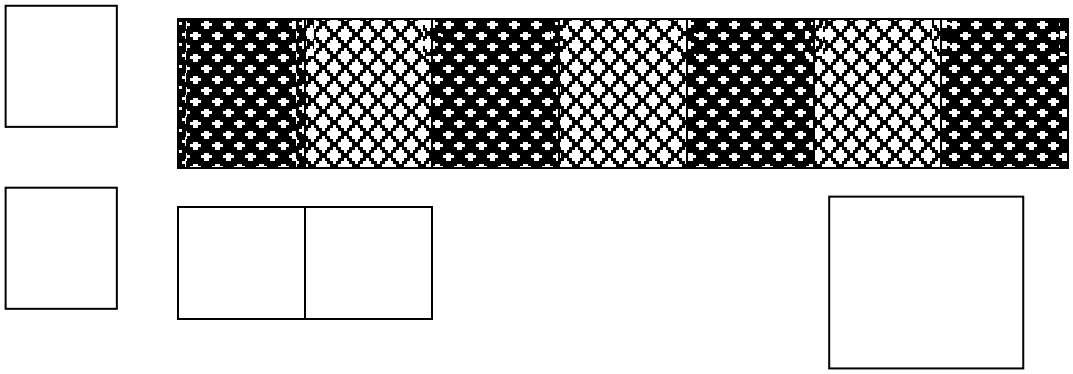

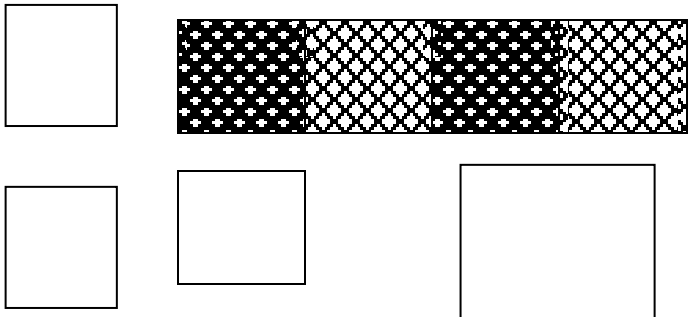

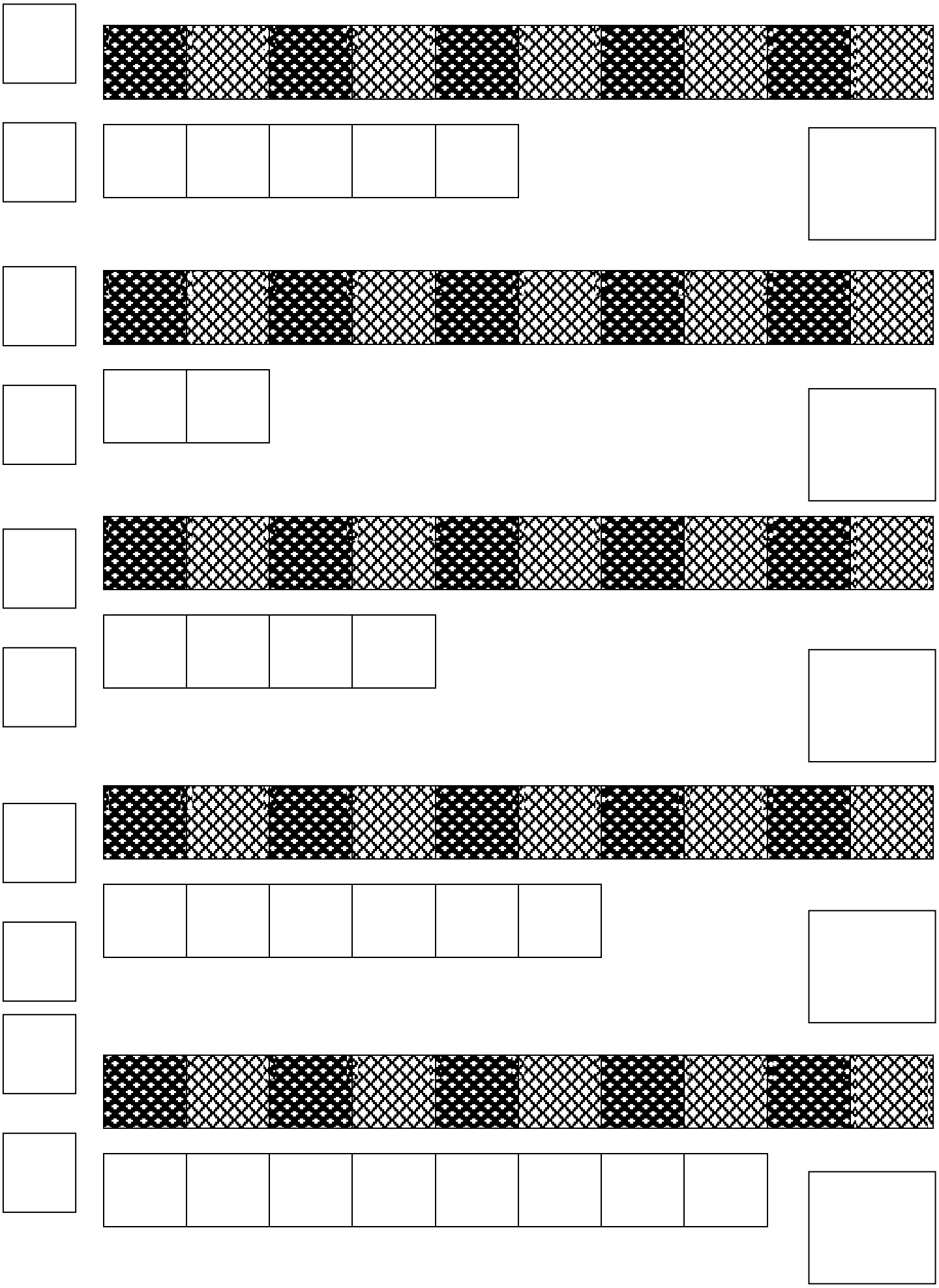

Сколько на рисунке бабочек? Раскрась штангу, ненужные части зачеркни. Запиши число.

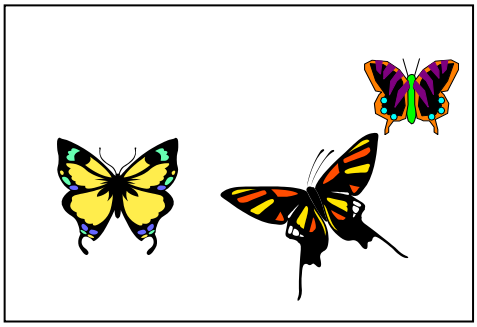

Сколько на рисунке птичек? Раскрась штангу, ненужные части зачеркни. Напиши число.

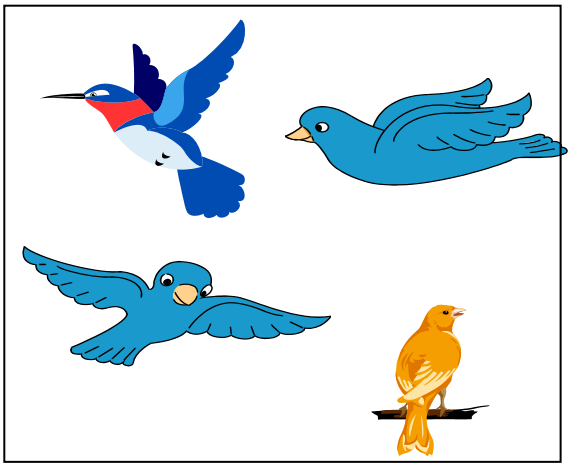

Чего больше и на сколько?

_____ больше на

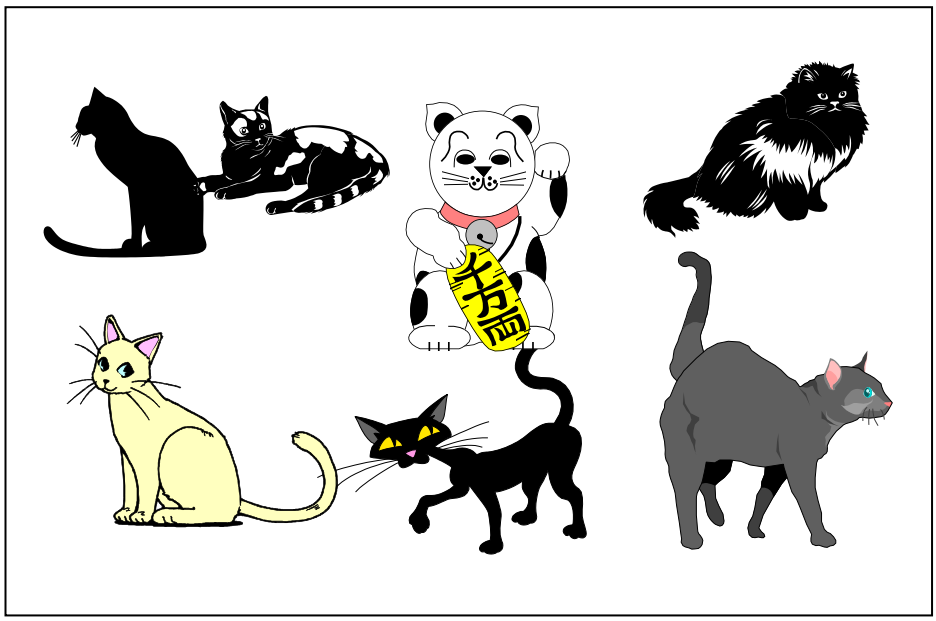

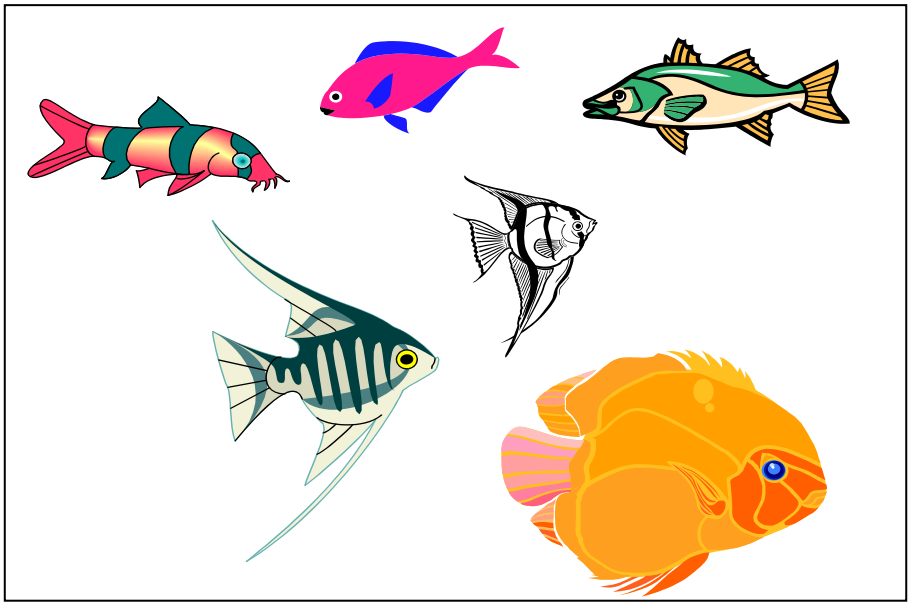

Чего больше и на сколько?

_____ больше на

Раскрась чётные количества синим, а нечётные – красным..

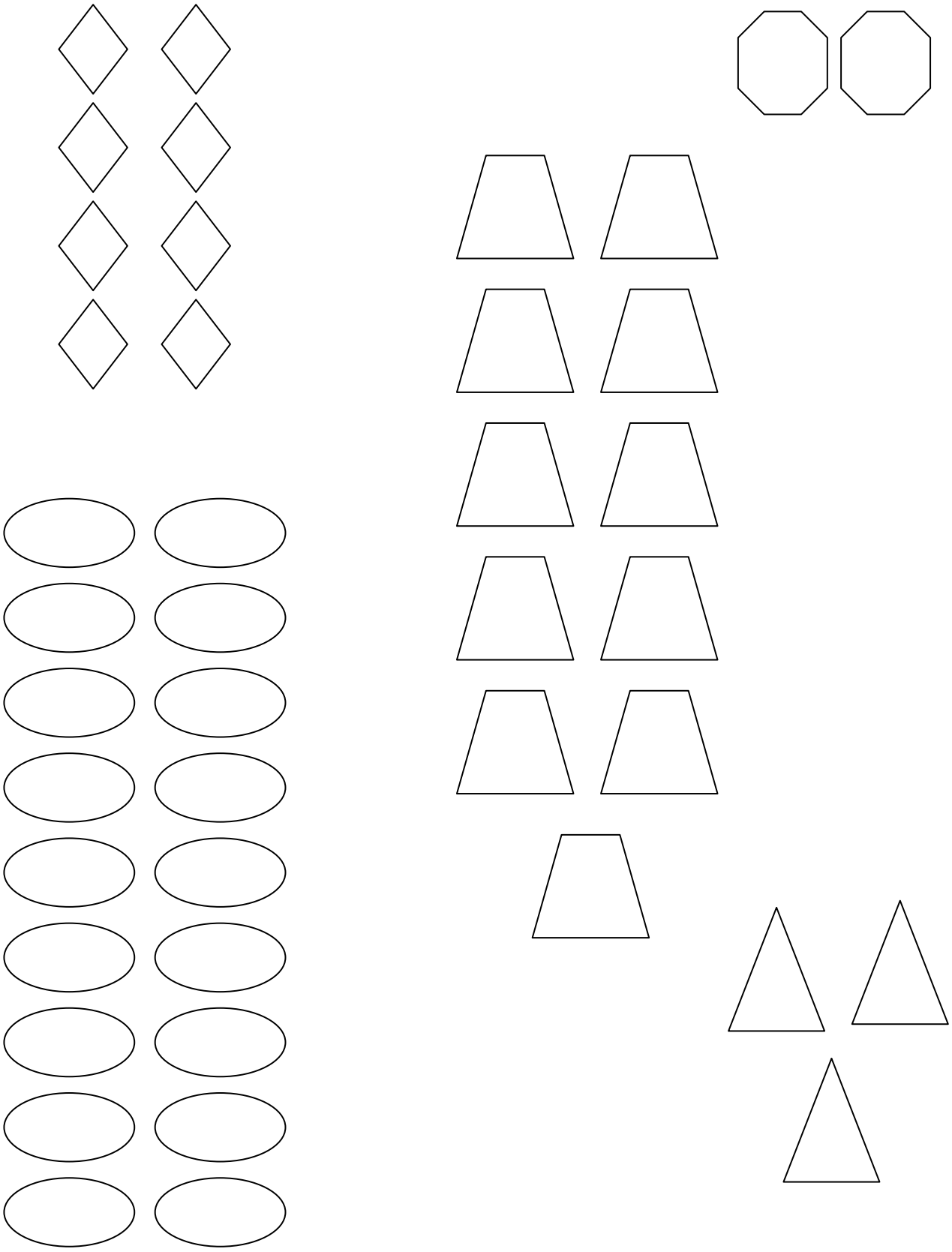

Раскрась чётные количества синим, а нечётные – красным..

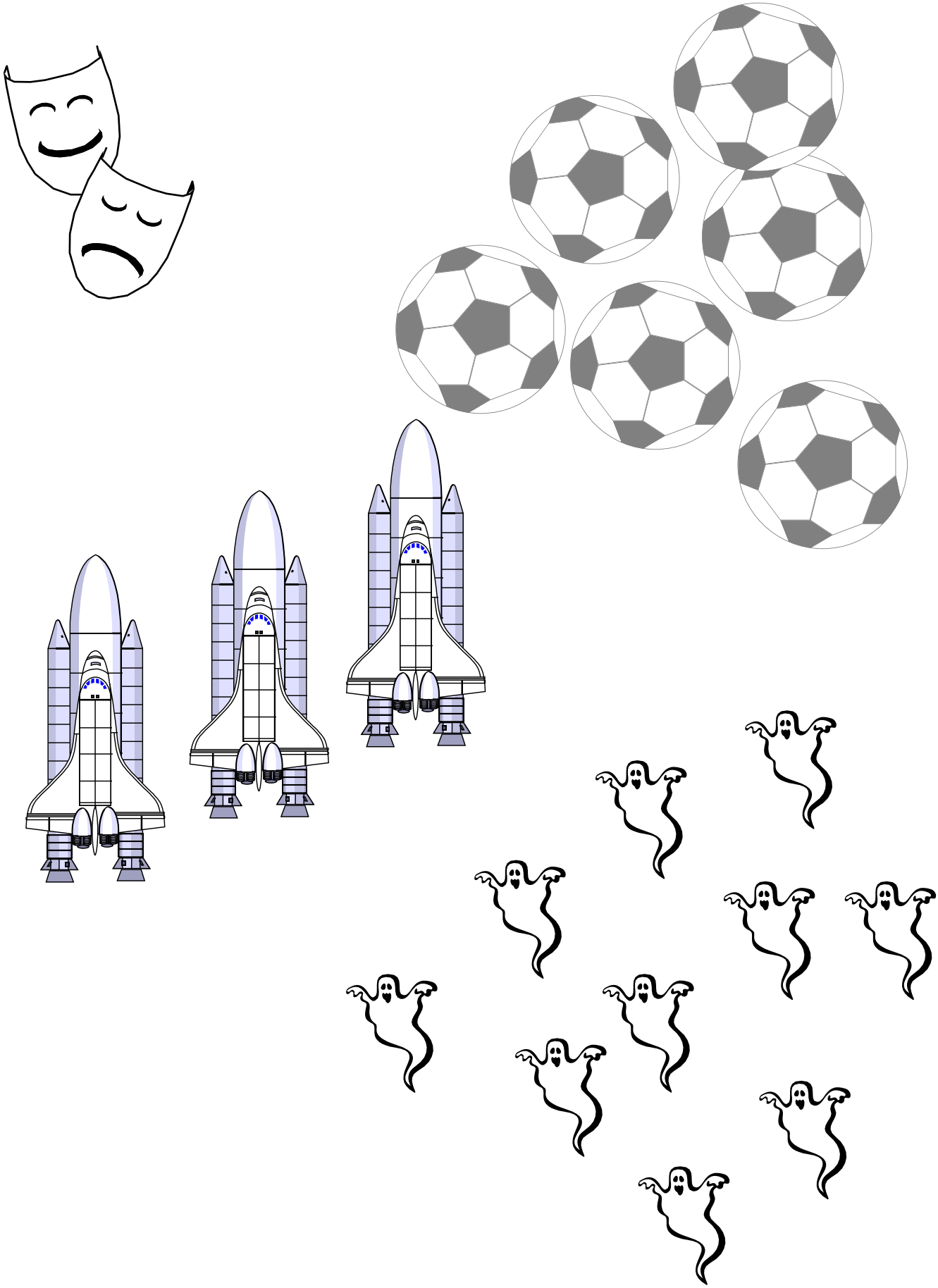

Раскрась бусины и напиши числа.

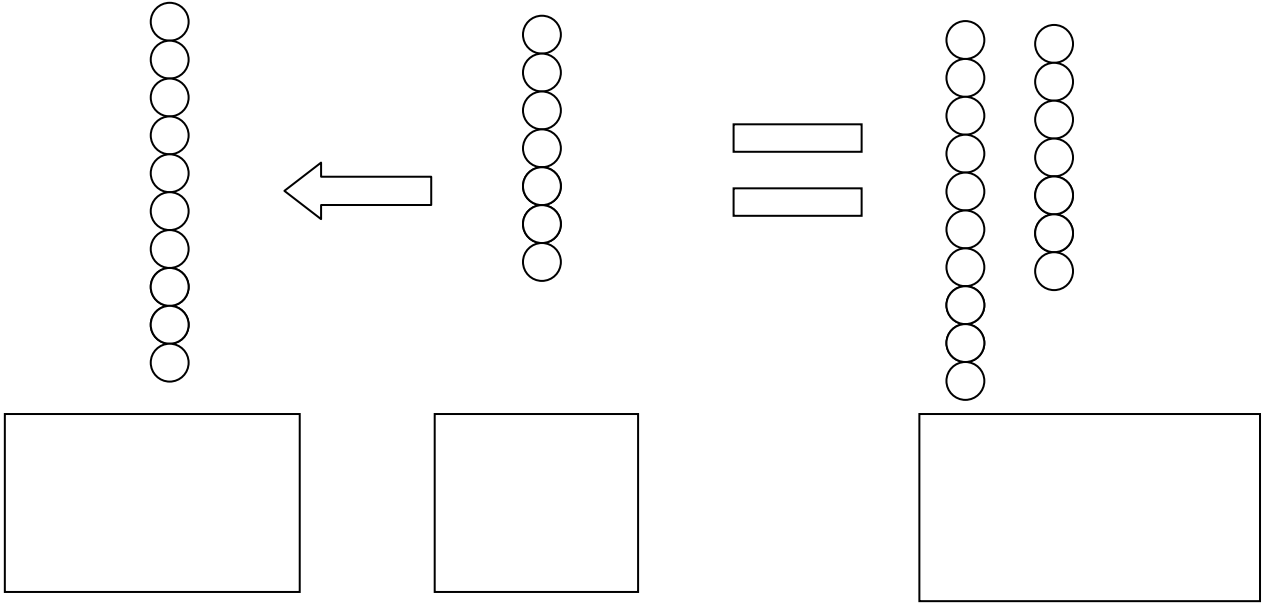

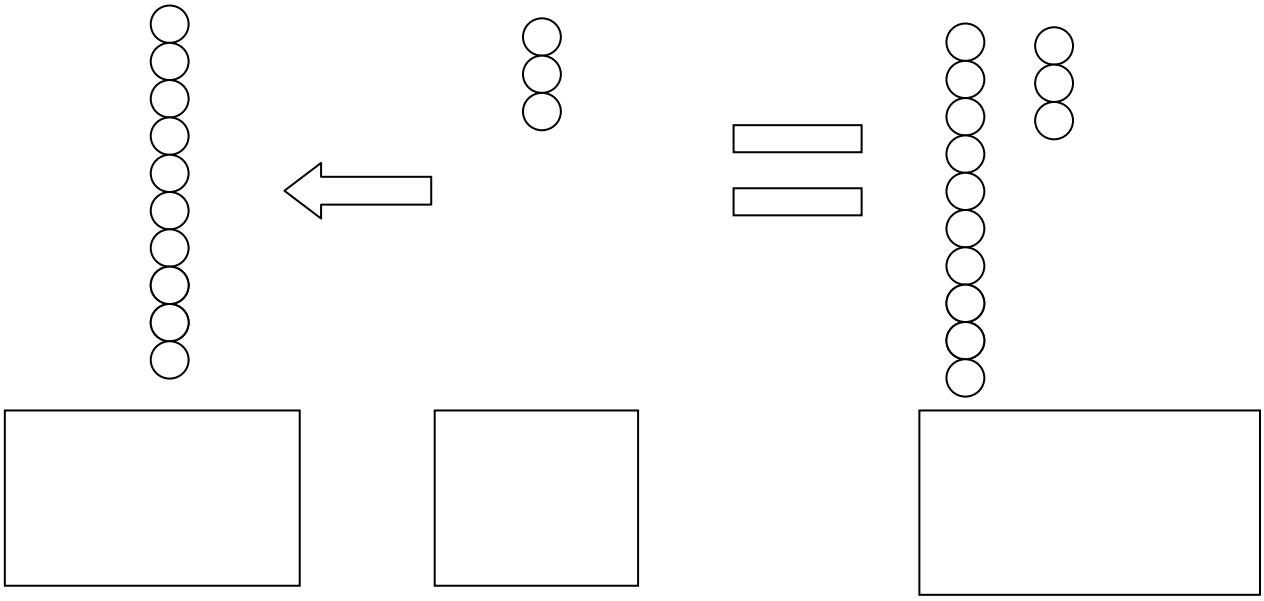

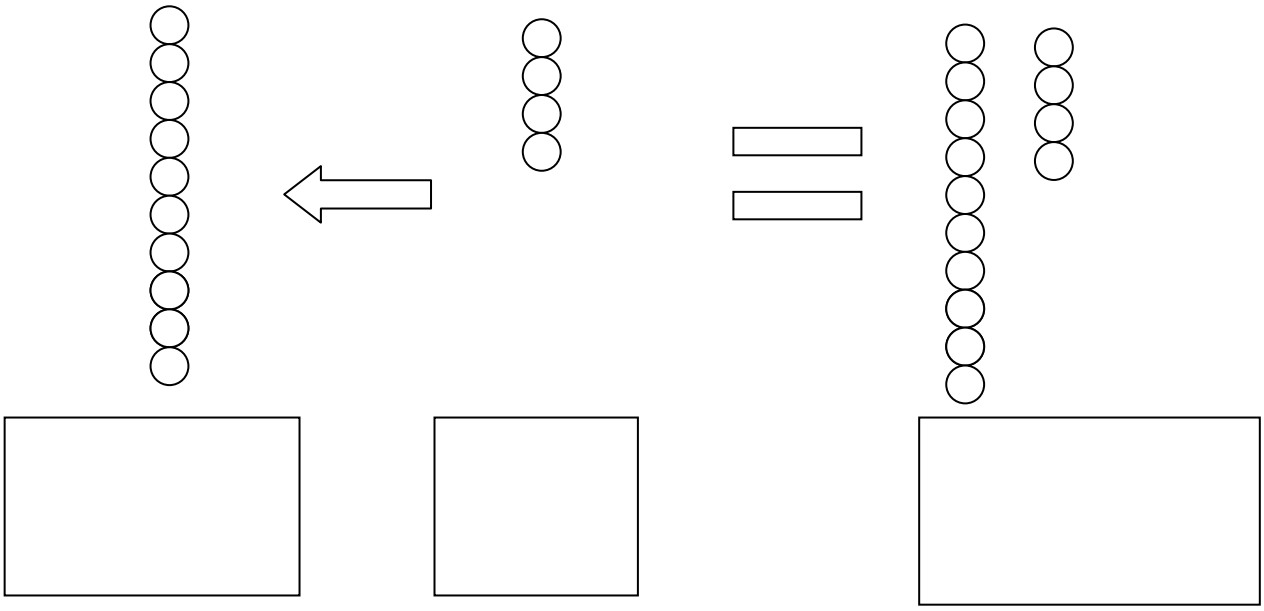

Раскрась бусины и напиши числа.

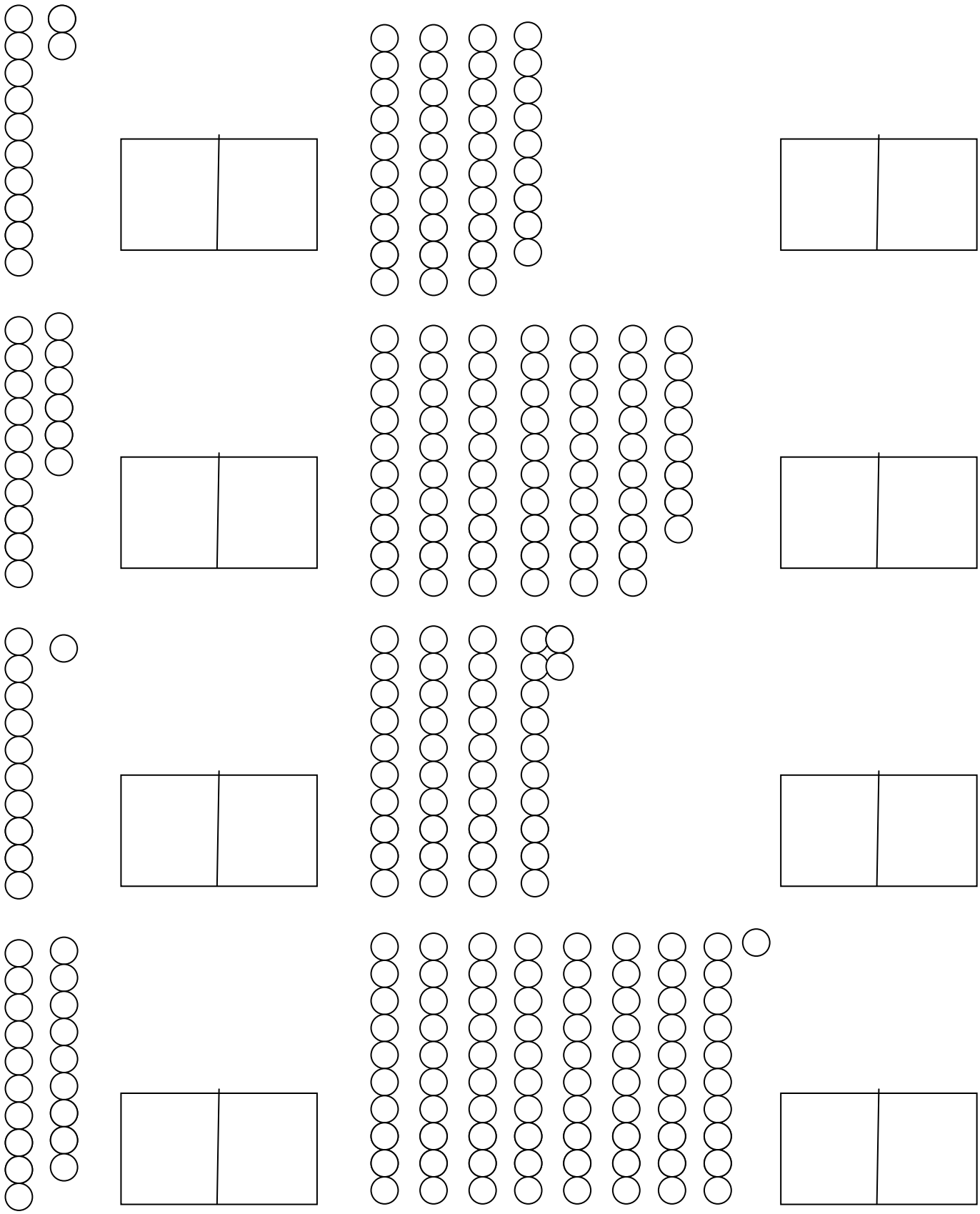

Раскрась бусины и напиши числа на стрелках.

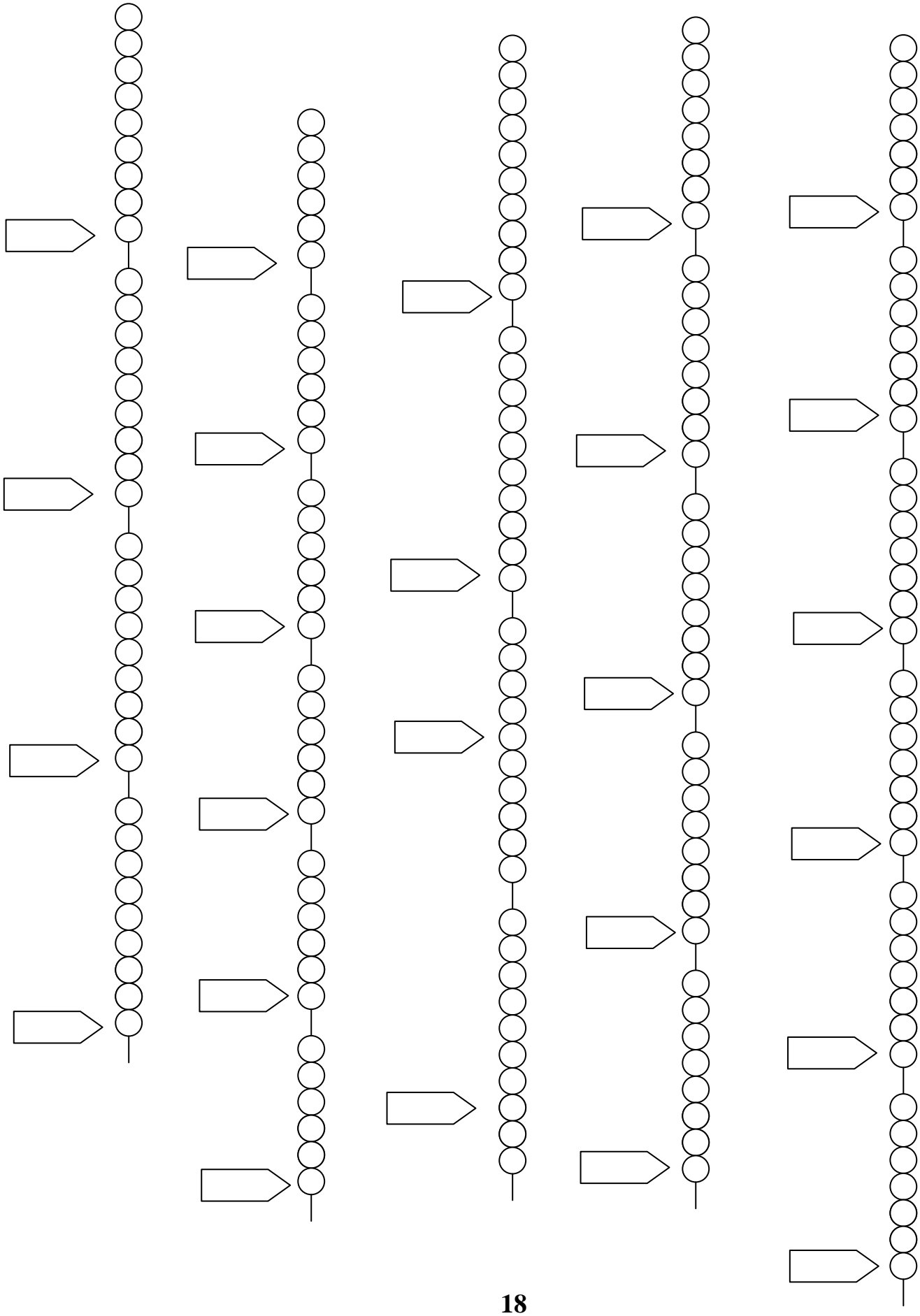

Раскрась бусины и напиши числа на стрелках.

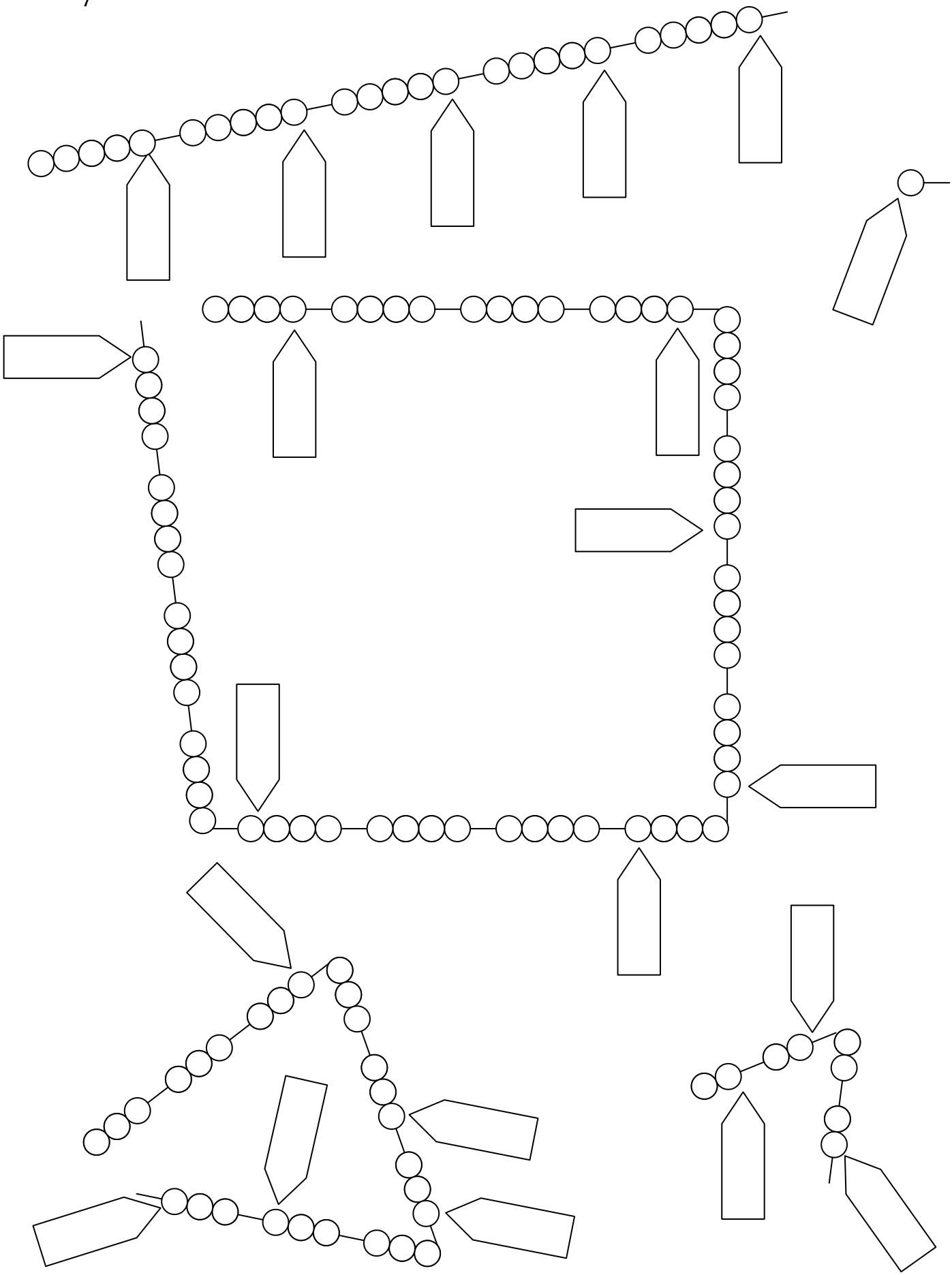

Впиши в клетки пропущенные числа.

1		3	4	5		7		9	10
11	12			15	16	17			20
		23	24		26		28	29	
31	32		34	35		37			40
41		43	44		46	47		49	
51	52			55		57		59	60
	62		64				68		70
71		73		75	76			79	80
81	82		84	85		87	88		
		93	94		96			99	

Раскрась слагаемые и реши примеры

1	2	3	4	5	6	7	8	9	10	11	12	13	14	15	16	17	18

5+7=12

8+6=

9+4=

3+8=

4+7=

5+9=

2+6=

8+4=

5+6=

9+8=

Раскрась слагаемые и реши примеры

1	2	3	4	5	6	7	8	9	10	11	12	13	14	15	16	17	18

6+8=☐

8+6=☐

9+3=☐

3+9=☐

4+8=☐

8+4=☐

2+6=☐

6+2=☐

7+6=☐

6+7=☐

Раскрась слагаемые и реши примеры

1	2	3	4	5	6	7	8	9	10	11	12	13	14	15	16	17	18

6+4=☐

4+6=☐

9+1=☐

1+9=☐

2+8=☐

8+2=☐

5+5=☐

7+3=☐

3+7=☐

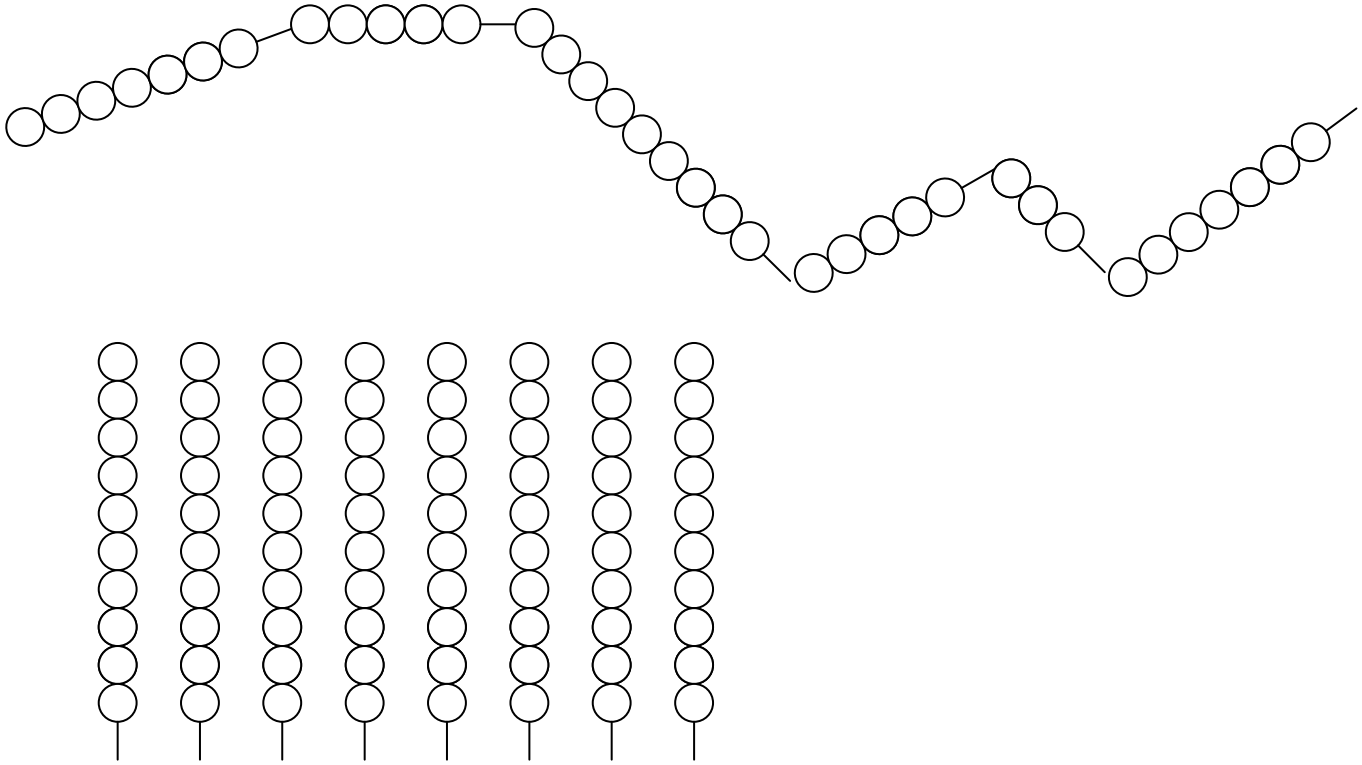

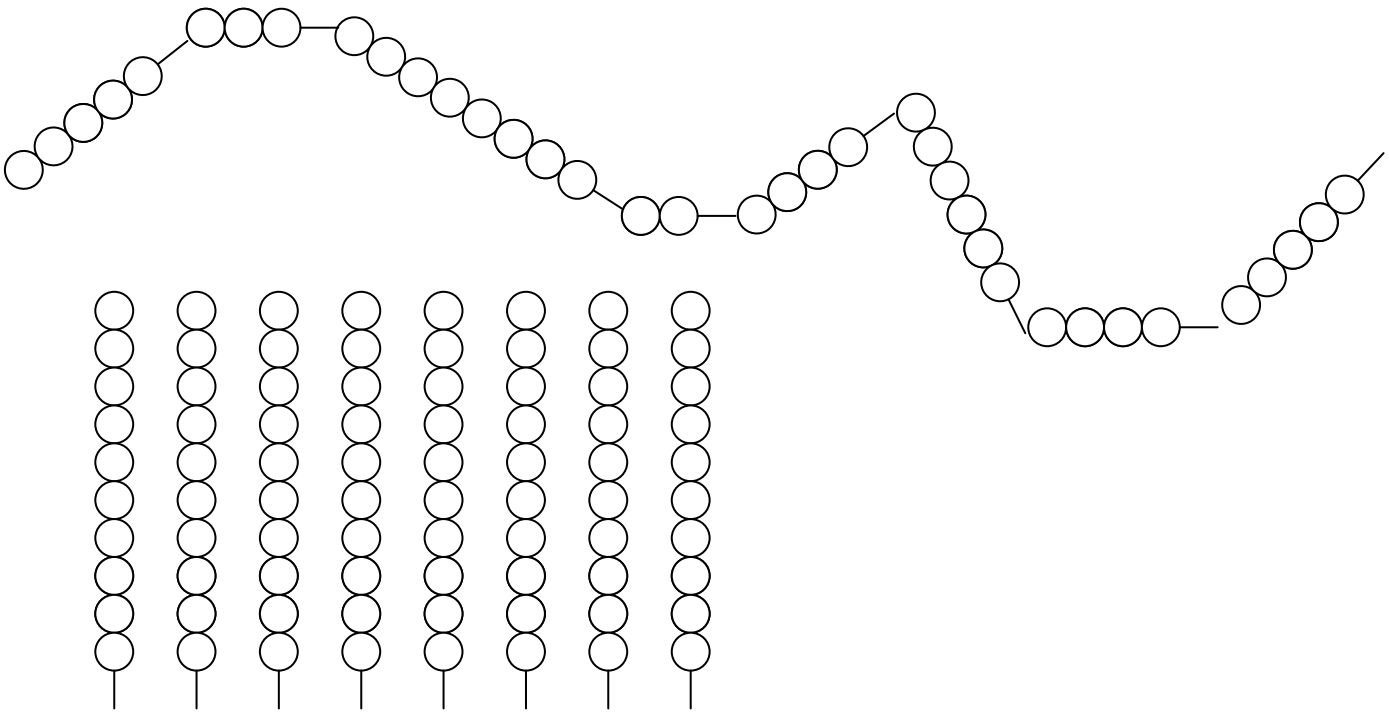

Раскрась стержни в змее в правильные цвета, посчитай. Раскрась нужное количество золотых стержней. Добавь чёрно-белый хвост, если нужно.

Раскрась стержни в правильные цвета. С каждым стержнем – десятком соедини два стержня, из которых его можно составить.

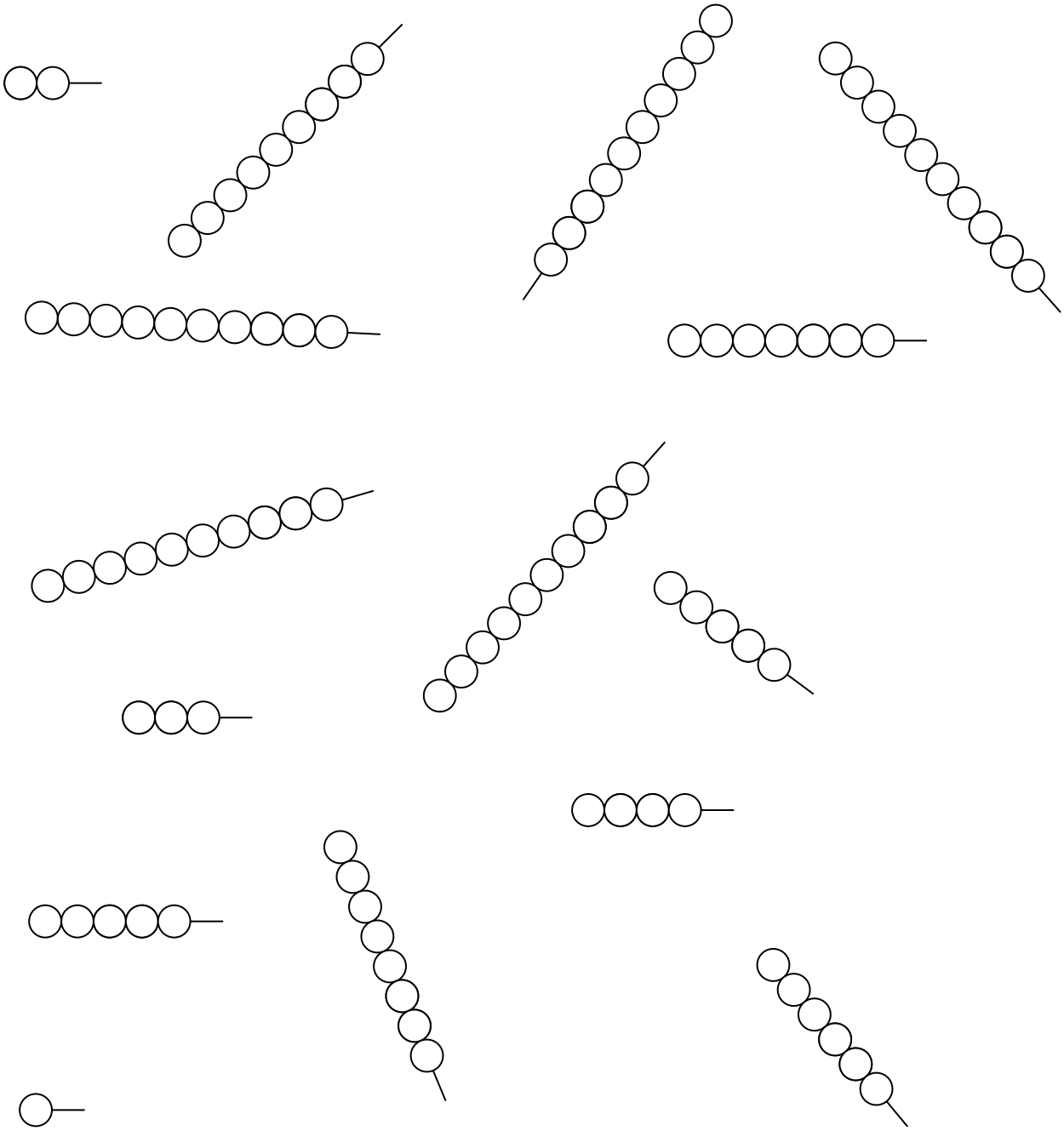

Раскрась стержни в правильные цвета. Сосчитай и запиши количество бусин.

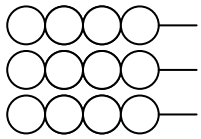

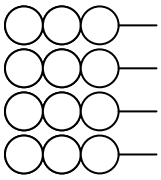

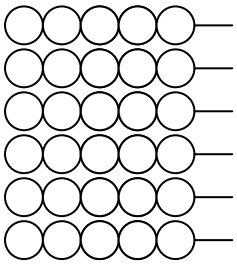

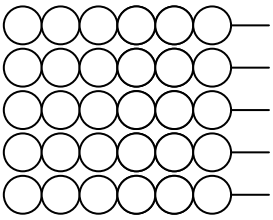

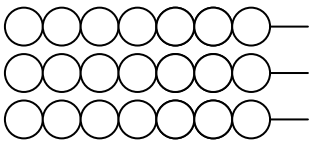

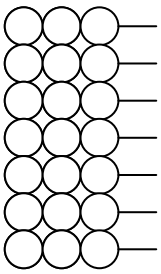

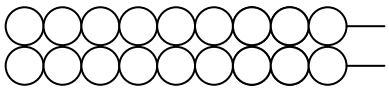

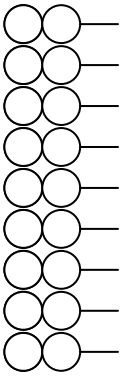

Межрегиональная Монтессори-Ассоциация

Щёлковский Монтессори-центр

тел. 8-901-546-75-78
8-926-46-45-111
nadsmir @ rambler.ru